Name _____ Date _____

5.5 Practice A

In Exercises 1 and 2, use the graph to solve the equation. Check your solution.

1.

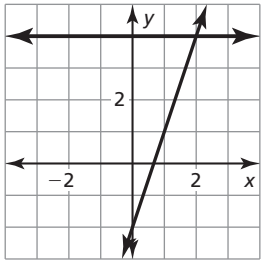

$3x - 2 = 4$

2.

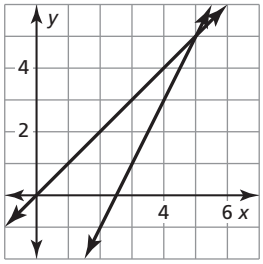

$x = 2x - 5$

In Exercises 3–6, solve the equation by graphing. Check your solution.

3. $x - 6 = 3x$

4. $-x = x - 4$

5. $x - 4 = -2x + 2$

6. $\frac{1}{3}x + 1 = x - 3$

In Exercises 7 and 8, solve the equation by graphing. Determine whether the equation has *one solution*, *no solution,* or *infinitely many solutions.*

7. $4x + 3 = 4x - 2$

8. $3x + 6 = 3(x + 2)$

9.

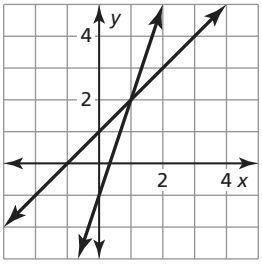

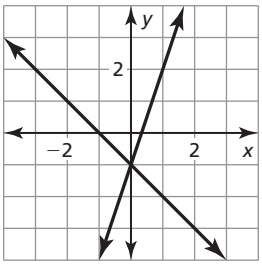

Use the graphs to solve the equation. Check your solutions.

$|3x - 1| = |x + 1|$

In Exercises 10 and 11, solve the equation by graphing. Check your solutions.

10. $|x + 6| = |-2x|$

11. $|x + 1| = |2x - 4|$

12. You need to rent a bowling lane. On Friday nights, you have two options. Option A is a \$20 lane rental plus \$3 per game. Option B is a \$35 lane rental with a maximum of 10 games. For what number of games is the total cost the same for each option?

Copyright © Big Ideas Learning, LLC
All rights reserved.